Comparing length: which is longer

Maths worksheets from urbrainy.com

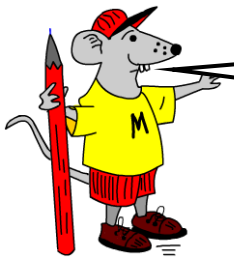

Please help me by drawing a circle around the longer creature in each question.

1.

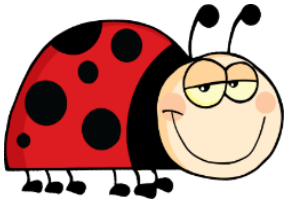

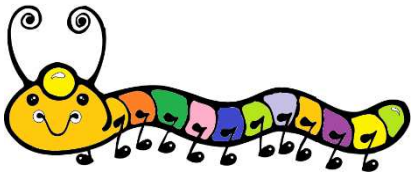

2.

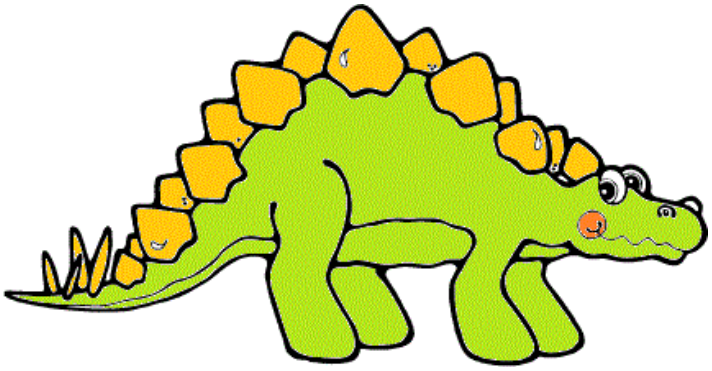

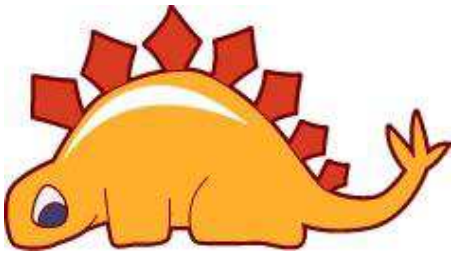

3.

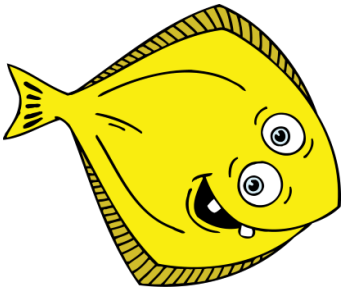

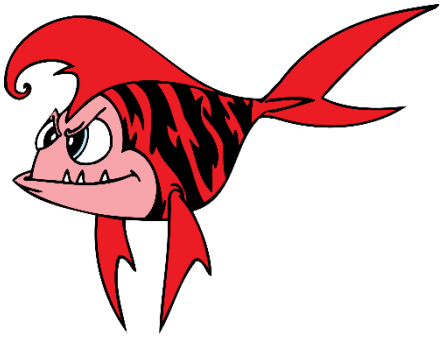

Name:

© URBrainy.com
some images © Graphics Factory.com

Comparing length: which is longer

Maths worksheets from urbrainy.com

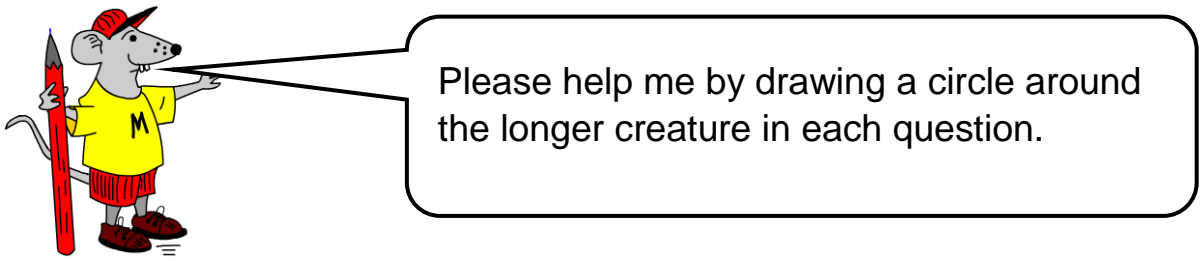

1.

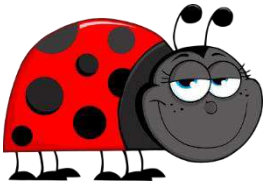

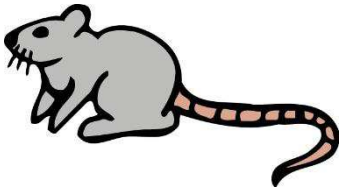

2.

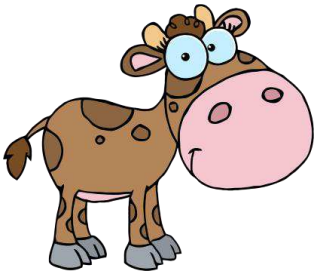

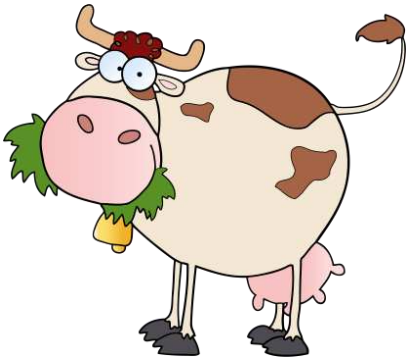

3.

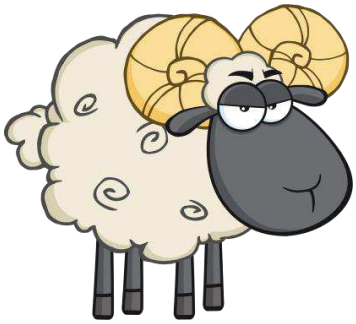

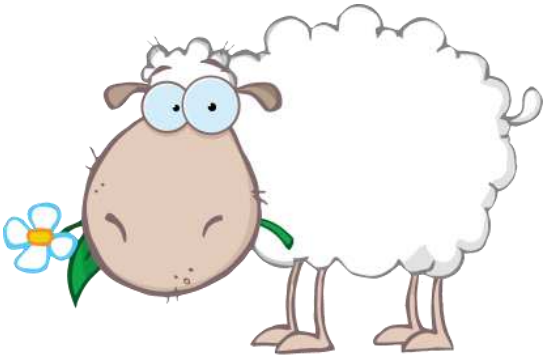

Name:

© URBrainy.com
some images © Graphics Factory.com

Comparing length: which is longer

Maths worksheets from urbrainy.com

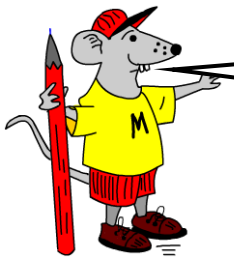

Please help me by drawing a circle around the longer creature in each question.

1.

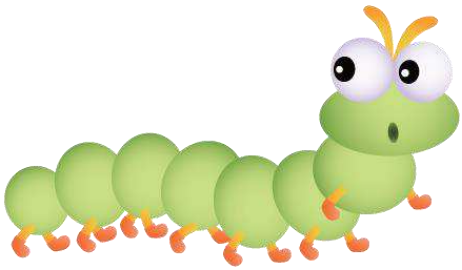

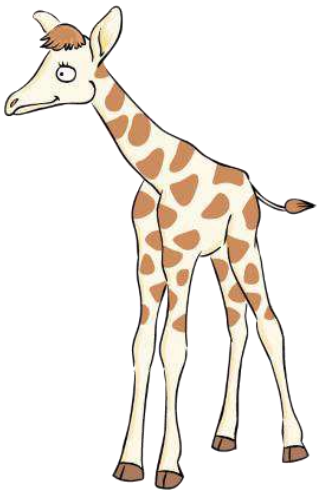

2.

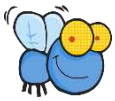

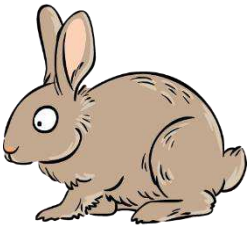

3.

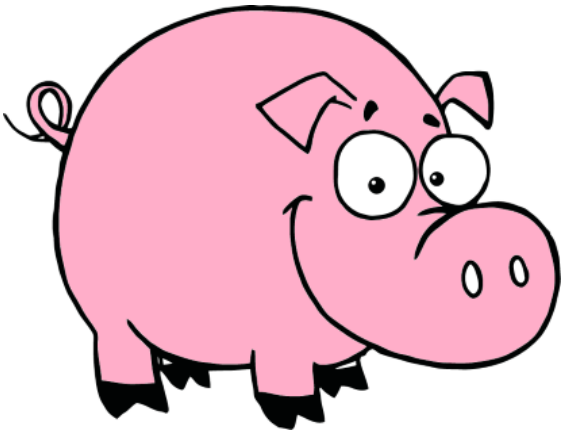

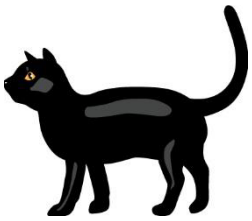

Name:

© URBrainy.com
some images © Graphics Factory.com

Comparing length: which is longer

Maths worksheets from urbrainy.com

Answers:

Page 1

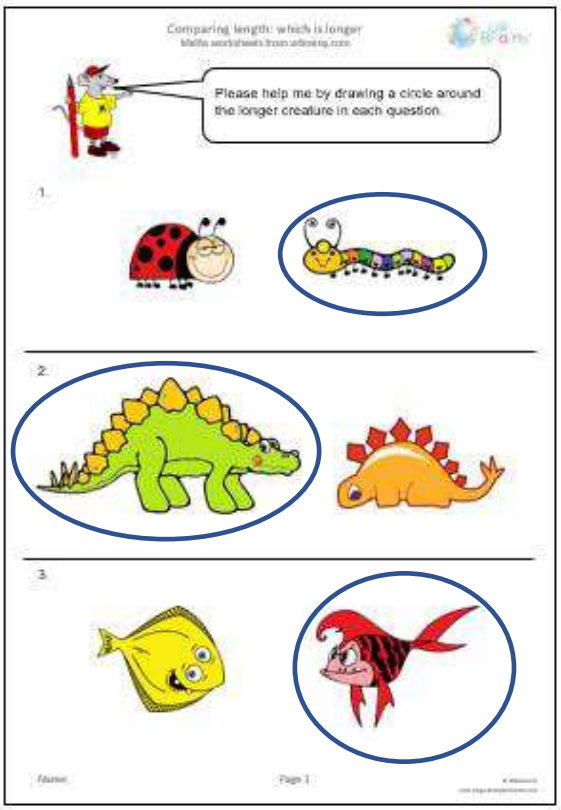

Page 2

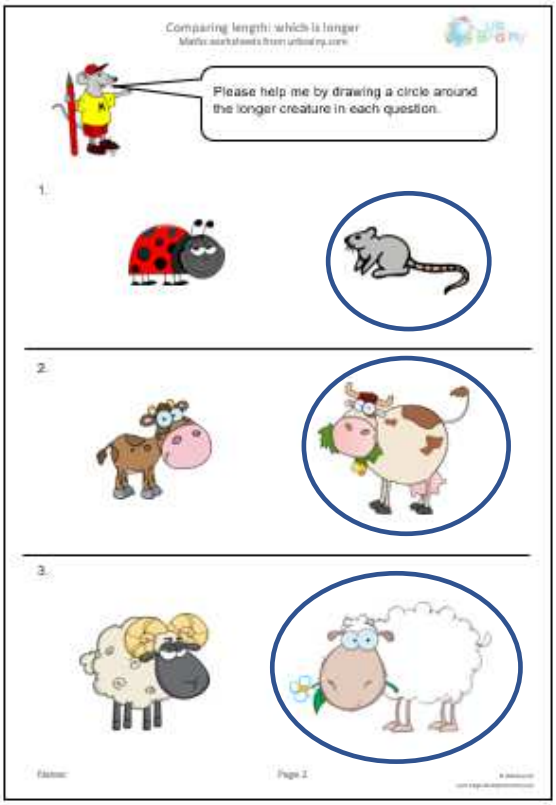

Page 3

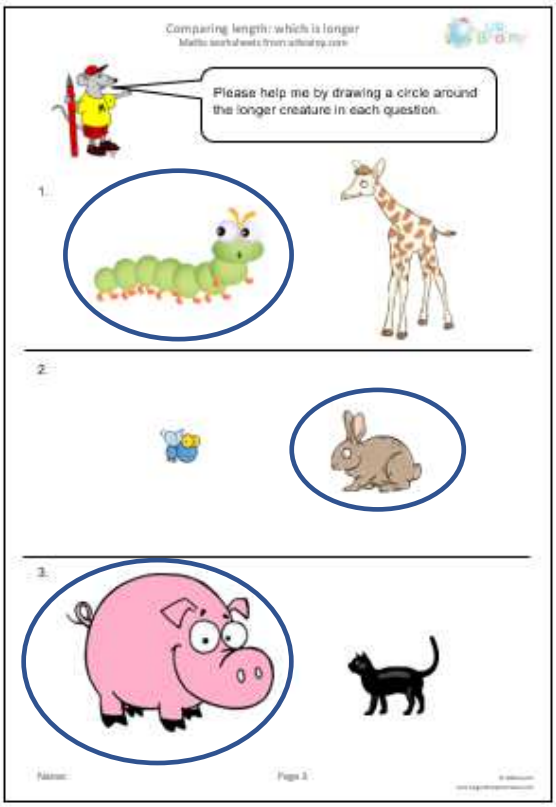

Name:

Page 4

© URBrainy.com
some images © Graphics Factory.com